Walking the Plank: Teacher Notes

Sunshine State Standards

MA.A.3.3.2
MA.D.1.3.1
MA.D.1.3.2
MA.D.2.3.1
MA.D.2.3.2
MA.E.1.3.1
MA.E.3.3.1

Math Abilities

Conceptual Understanding
- Data Collection
- Graphing Calculators
- Interpret Data

Procedural Knowledge
- $y = mx + b$
- Graphing Linear Equations
- Make Predictions

Process Standards

Problem Solving
Reasoning
Communication
Connections
Representation

Hook

Ever thought you could lose weight by the foot, not the pound?

Group Arrangement

Students work as a whole class

Tools

- 1 bathroom scale
- 2 textbooks
- 1- 2’ X 8’ plank

Procedure

1.

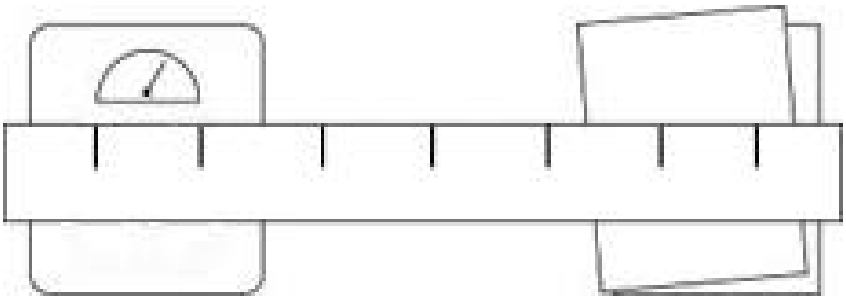

Collect the Data:

   Mark the 2’ x 8’ plank into one foot increments

   Place the plank on the bathroom scale and textbooks as shown below:

   Weigh a volunteer at each of the designated locations on the plank.

Independent Variable, X Distance from Scale (Feet)	**Dependent Variable, Y Weight (Pounds)**
0	
1	
2	
3	
4	
5	
6	

2. Graph the Data
   Use "Distance from Scale (Feet)" as the horizontal scale and "Weight (Pounds)" as the vertical scale. Plot ordered pairs (X,Y).

3. Read the Results
   Looking at your graphed points, do they appear to lie along a straight line or curve? Draw the line that best fits your data. Use the graph to answer the following:

   A. Find the weight reading for the distances from the scale.
      3.5 feet, _____ pounds
      5.25 feet, _____ pounds
      7 feet, _____ pounds

   B. How much does the weight reading decrease each time the person moves another foot away from the scale? ___ _____ How can you tell this from the graph? _____ _____

C. What is the person's weight when standing directly on the scale? _____ How can you tell this from the graph?

_____

4. Describe in words how to determine the weight reading if you know how many feet the person is from the scale.

5. Use your description to predict the weight reading for the person when standing 4.75 feet from the scale. Show your work.

6. Describe by equation how to determine the weight reading (Y) if you know how many feet away (X) the person is from the scale:
   Y= _____

7.

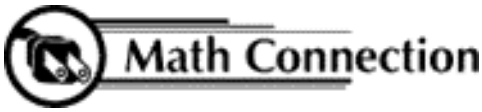

Use your equation to predict the weight reading for the person when standing 6.5 feet away from the scale.

As a result of this activity, students will learn how to collect, graph and interpret data.